Name _____ Date _____

Pumpkin Picking!

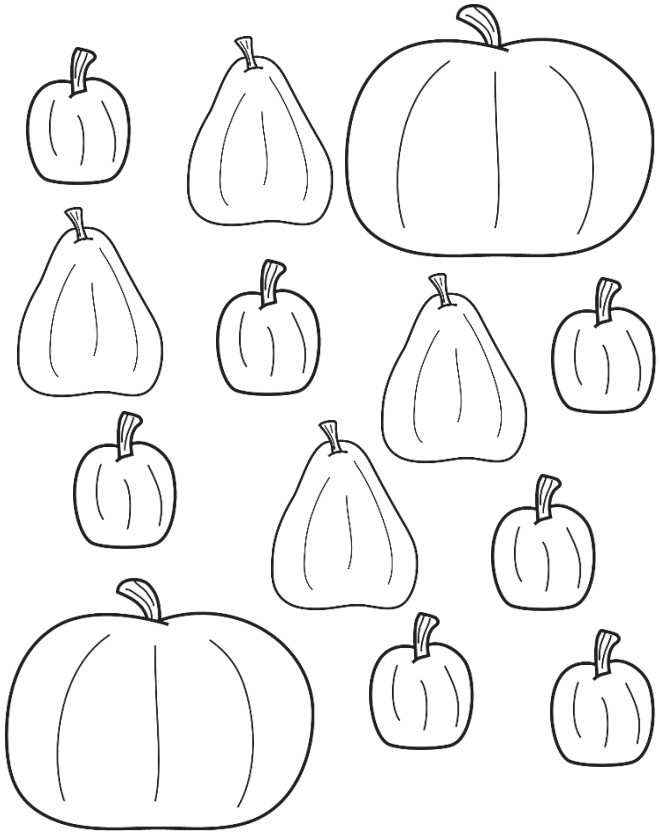

Directions: Sam is at the pumpkin patch. He picks three different shapes of pumpkins. Create a tally chart to show how many of each pumpkin Sam picked.

Pumpkin Shapes Tally Chart

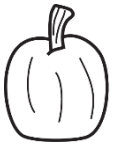	
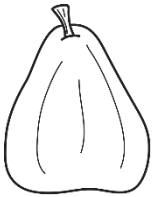	
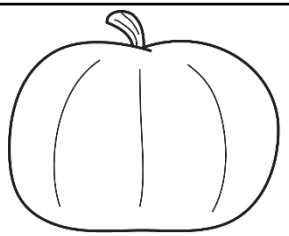	

1. Circle the type of pumpkin Sam picked the most of: 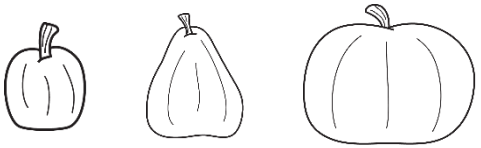

2. Circle the type of pumpkin Sam picked the least of: 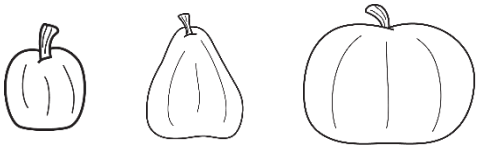

3. How many pumpkins did Sam pick in all? _____

Created © 2013 by Christina DeCarbo