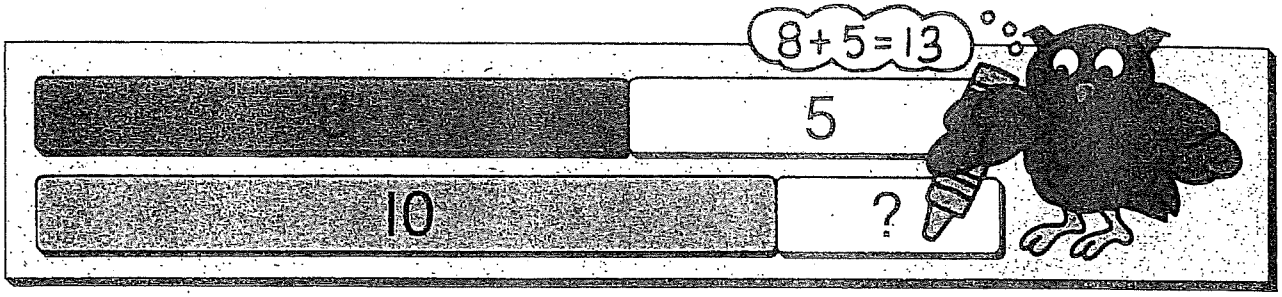

Color the missing strip. Then solve the equation.

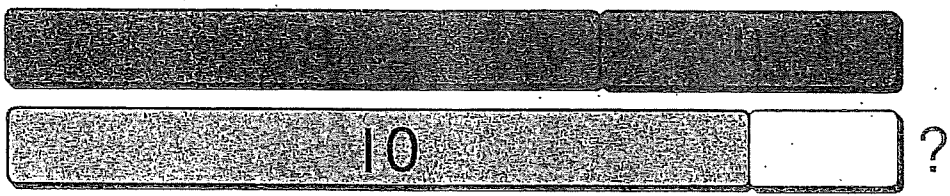

$8 + 4 = \square$

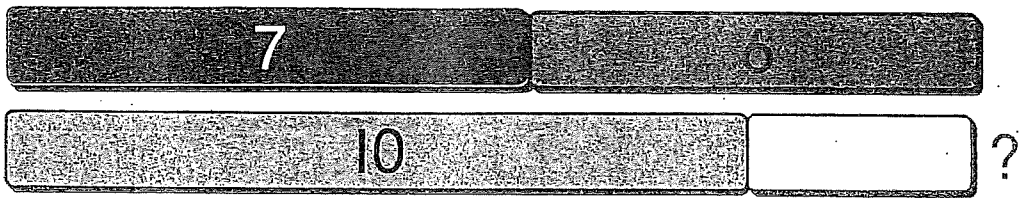

$7 + 6 = \square$

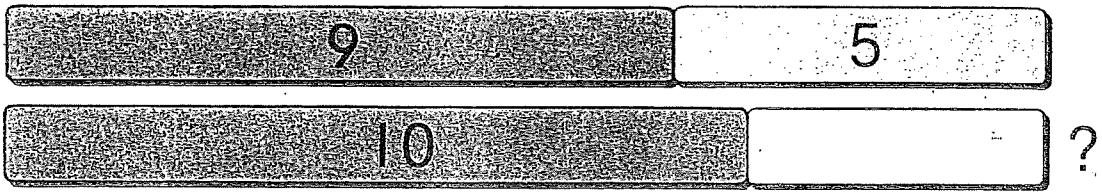

$9 + 5 = \square$

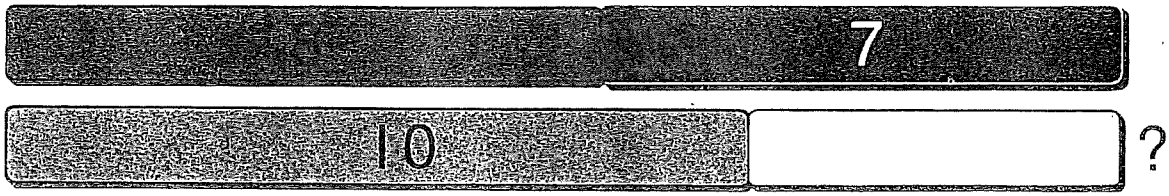

$8 + 7 = \square$

Addison-Wesley All Rights Reserved.