NS2-43 Doubles

☐ Draw the same number of dots on the other side.
☐ Write a doubles sentence.

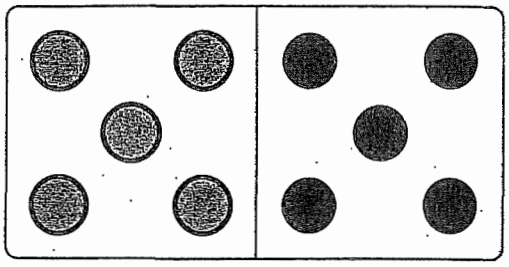

10 is dou

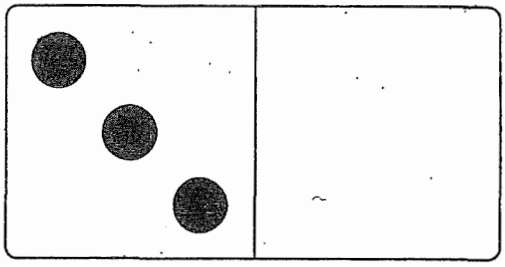

____ is double ____

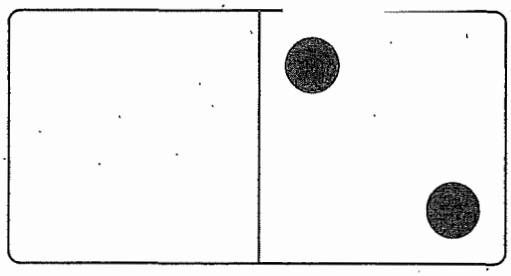

____ is double ____

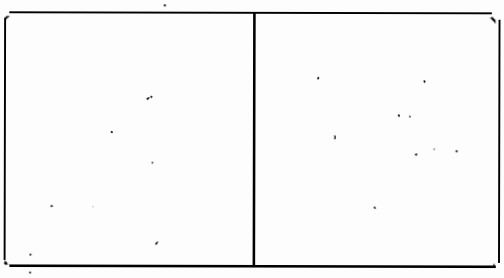

____ is double ____

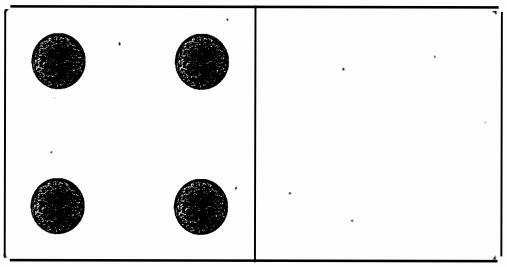

_____

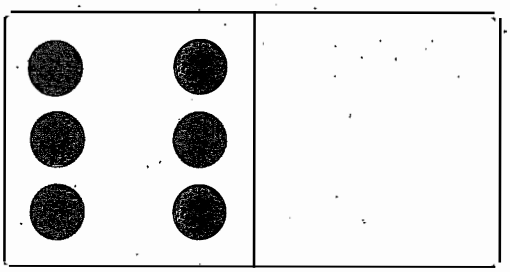

_____