Cubes and Rectangular Prisms

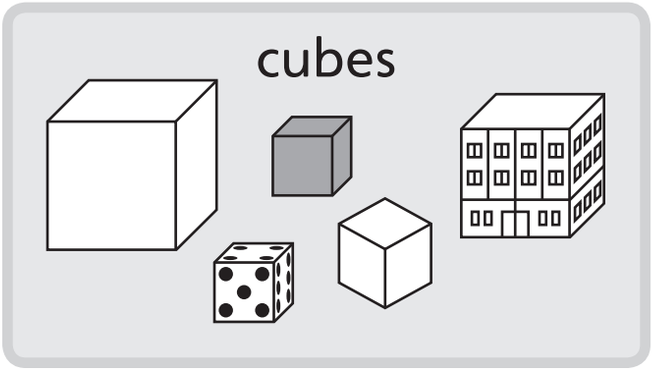

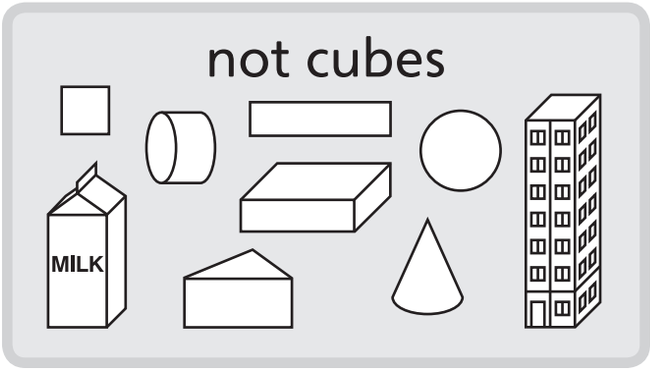

☐ Circle the objects that look like cubes.

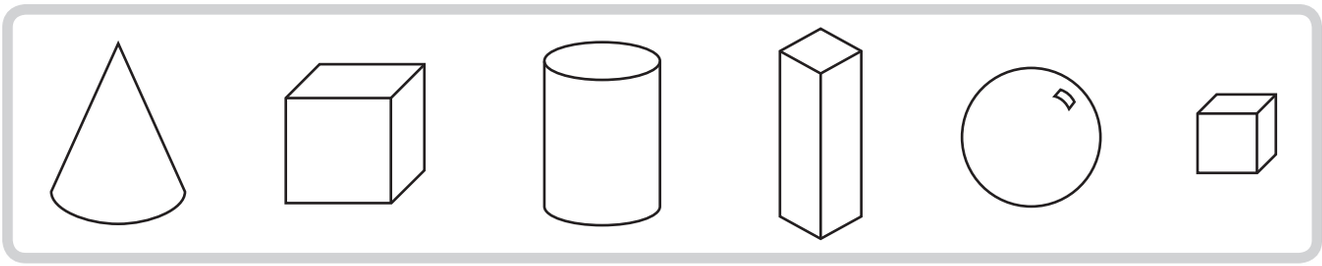

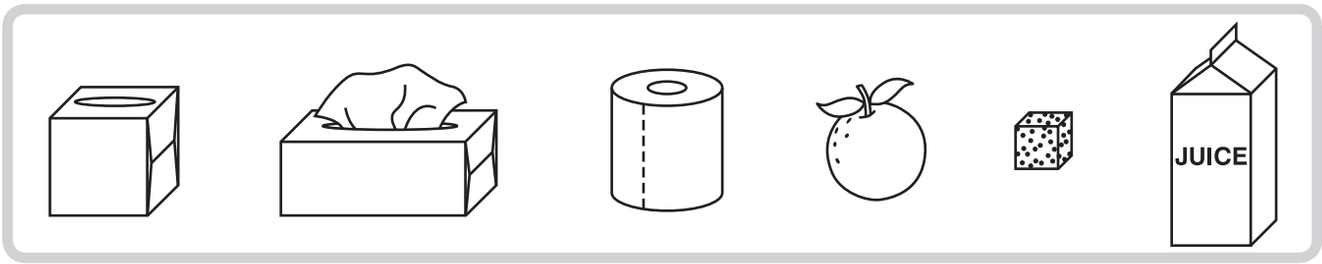

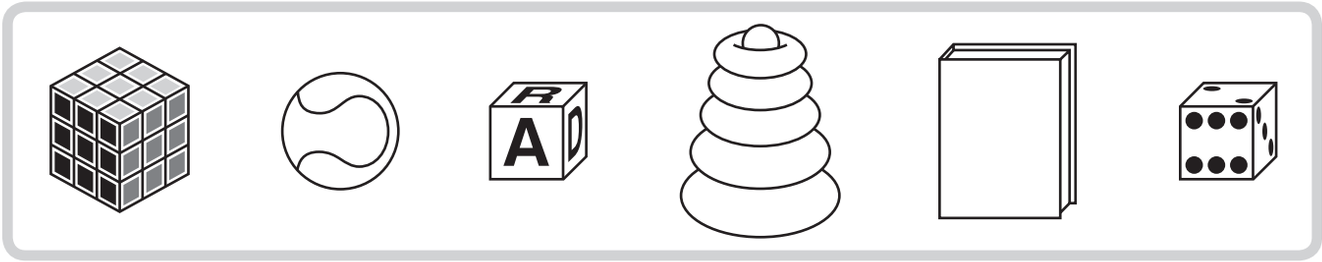

☐ Draw 2 more objects that are almost cubes.

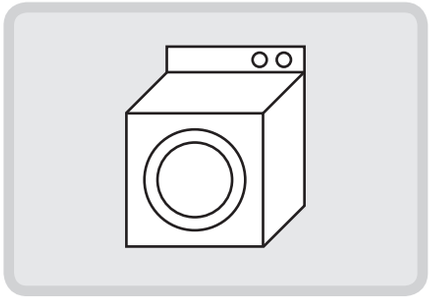

COPYRIGHT © 2017 JUMP MATH: NOT TO BE COPIED

CA 1.2 AP Unit 16 V3.indd 141 9/29/17 1:45:13 PM

rectangular prisms

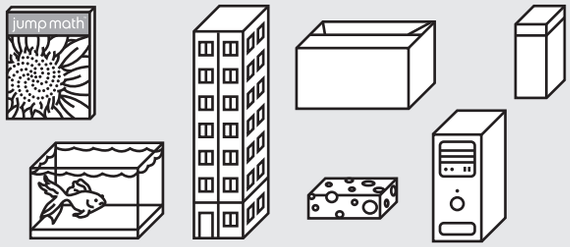

not rectangular prisms

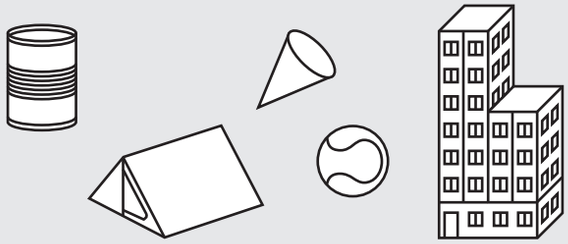

☐ Circle the objects that look like rectangular prisms.

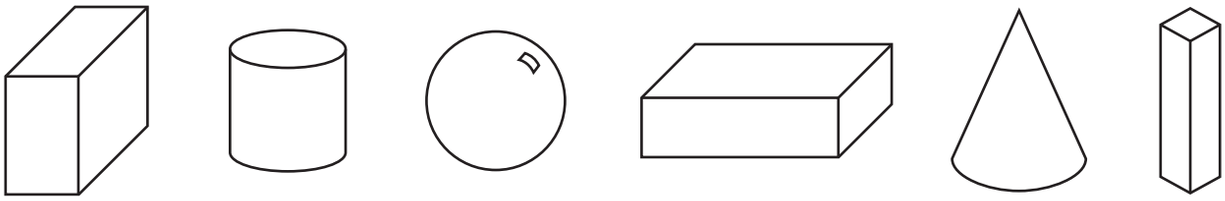

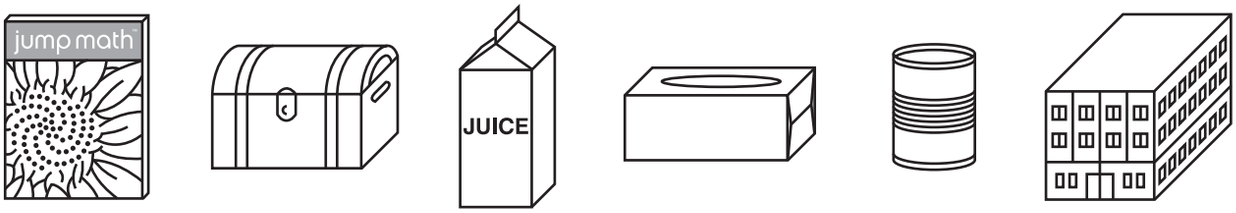

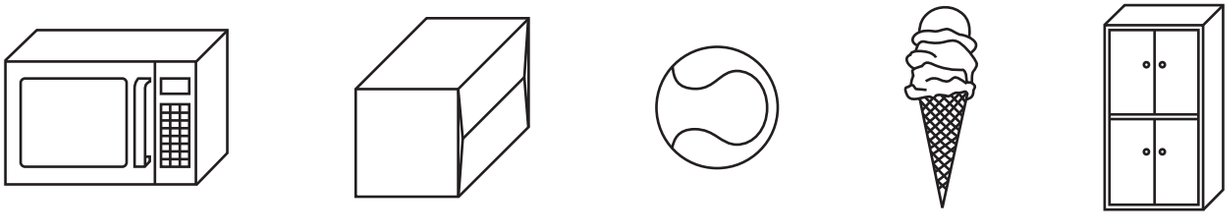

☐ Draw objects that look like rectangular prisms.

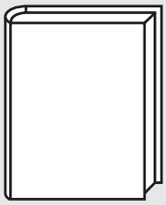

COPYRIGHT © 2017 JUMP MATH: NOT TO BE COPIED

CA 1.2 AP Unit 16 V3.indd 142 9/29/17 1:45:13 PM

Spheres, Cylinders, and Cones

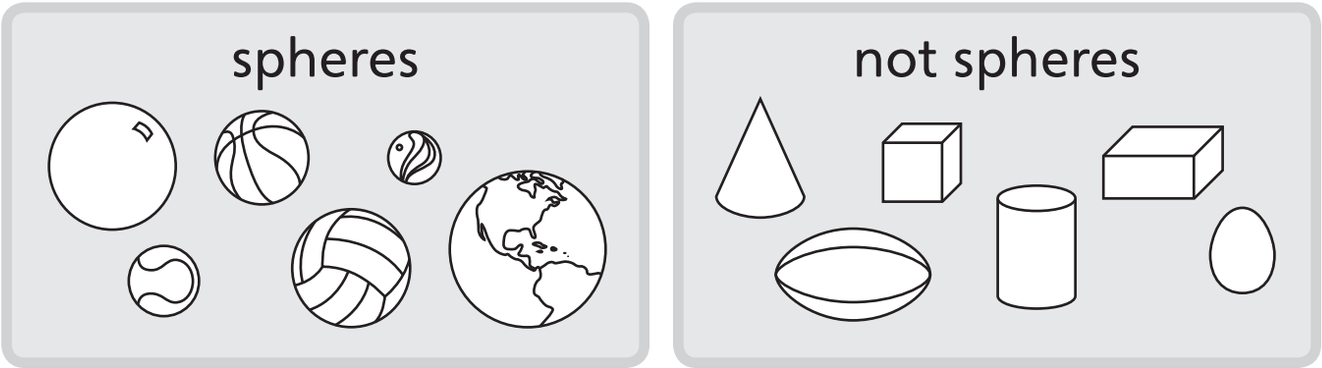

☐ Circle the objects that look like spheres.

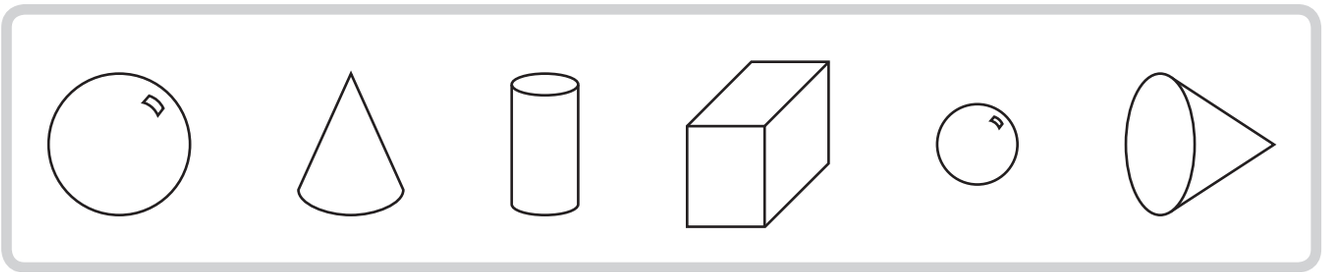

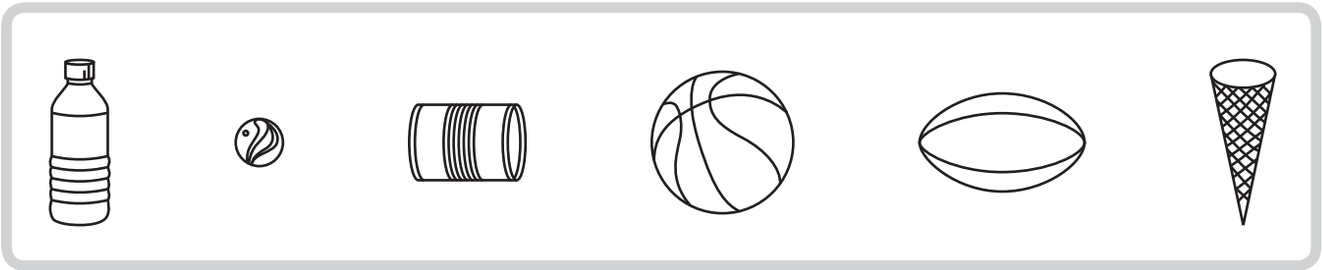

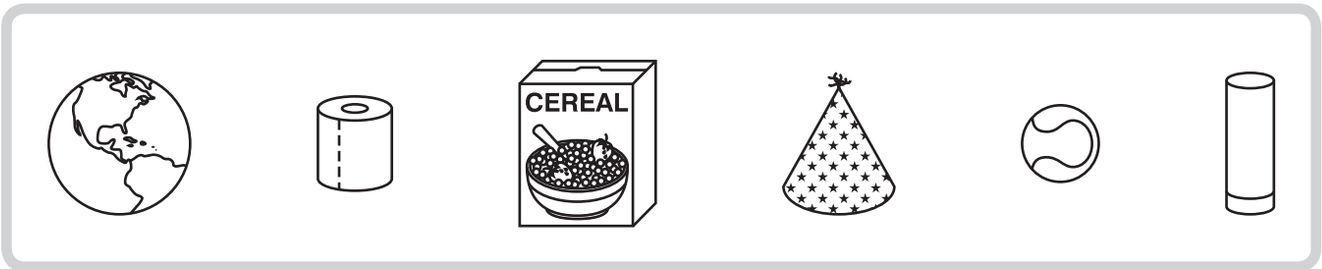

☐ Draw 2 more objects that are almost spheres.

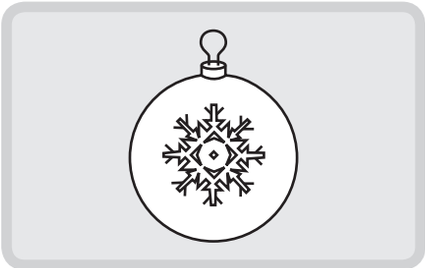

COPYRIGHT © 2017 JUMP MATH: NOT TO BE COPIED

CA 1.2 AP Unit 16 V3.indd 143 9/29/17 1:45:13 PM

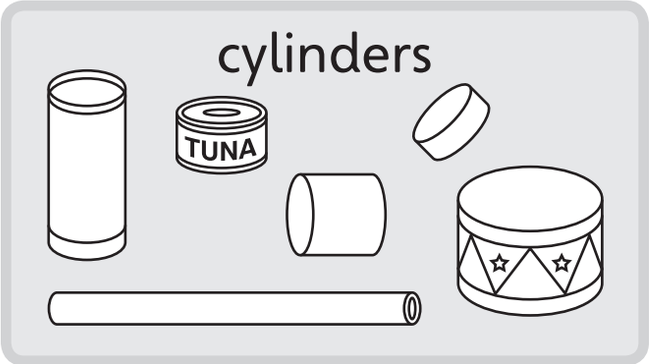

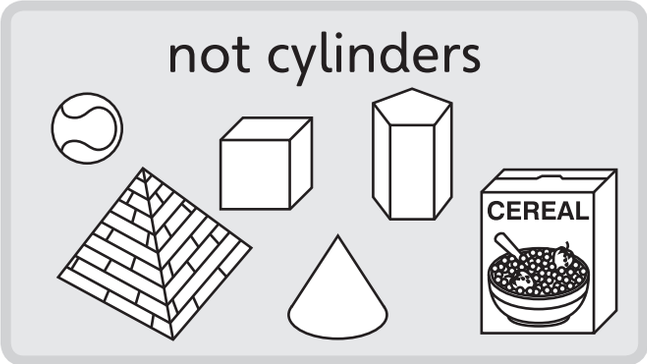

☐ Circle the objects that look like cylinders.

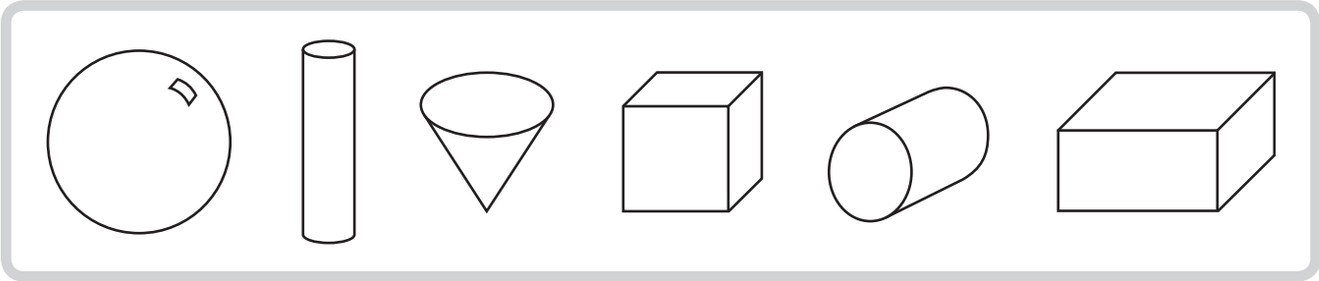

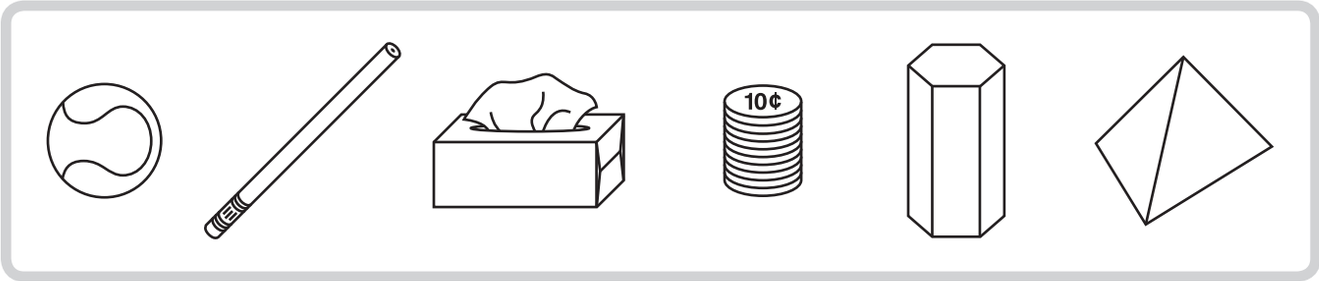

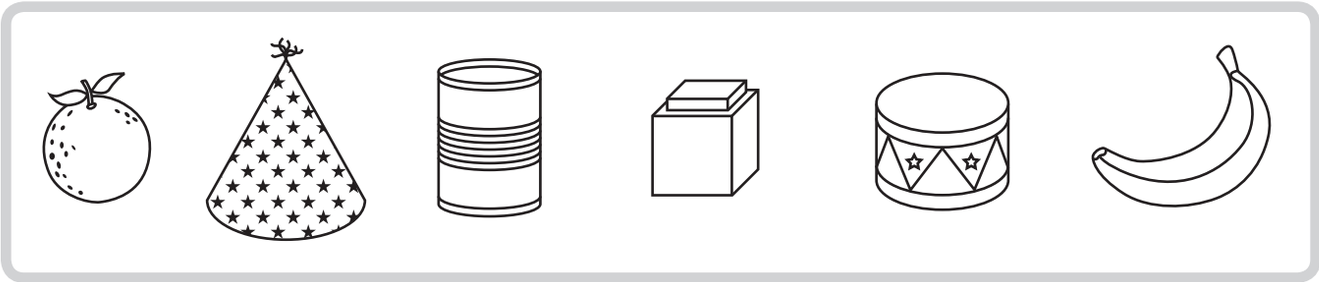

☐ Draw 2 more objects that are almost cylinders.

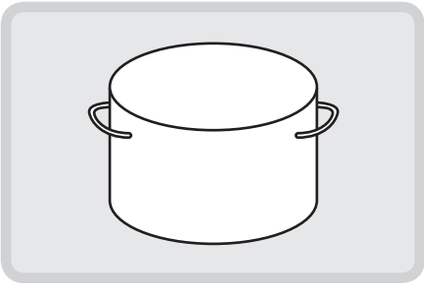

COPYRIGHT © 2017 JUMP MATH: NOT TO BE COPIED

CA 1.2 AP Unit 16 V3.indd 144 9/29/17 1:45:13 PM

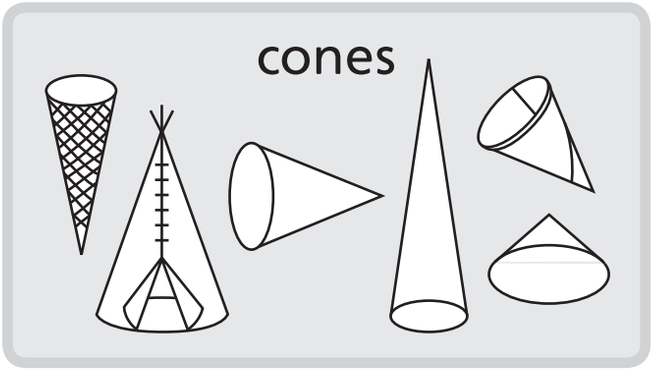

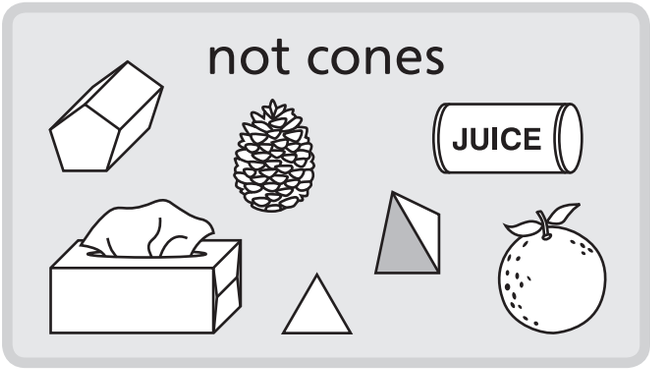

☐ Circle the objects that look like cones.

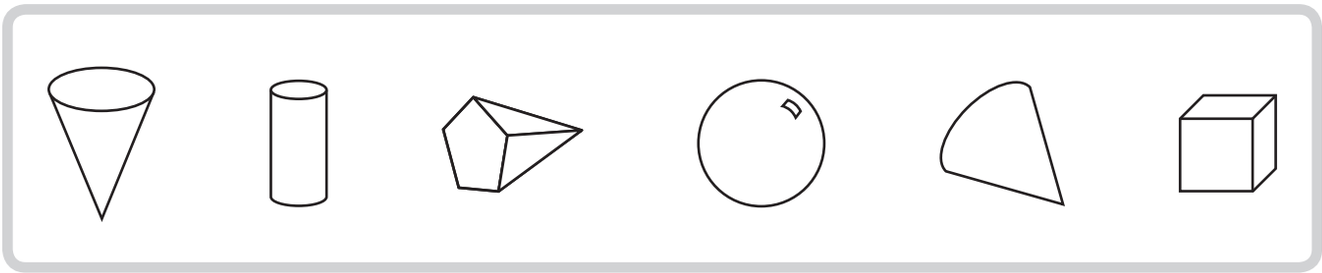

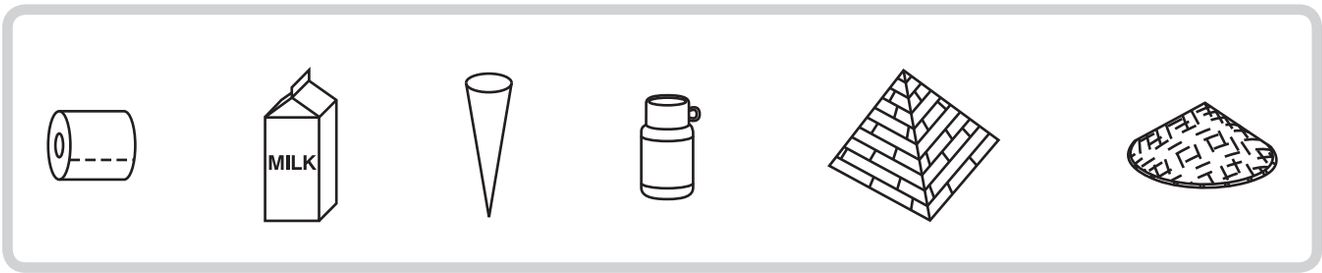

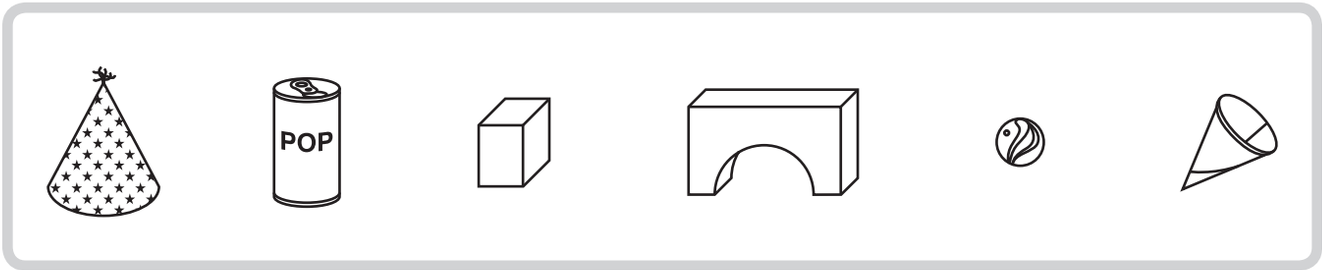

☐ Draw 2 more objects that are almost cones.

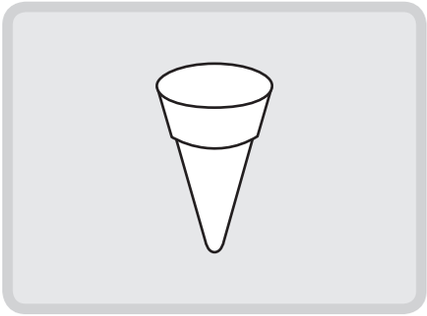

COPYRIGHT © 2017 JUMP MATH: NOT TO BE COPIED

CA 1.2 AP Unit 16 V4.indd 145 10/12/17 10:39:40 AM