LA MESURE DES OBJETS

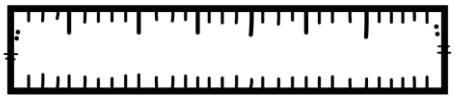

Mesure avec ta règle les images suivantes et inscris les mesures selon l'unité demandée.

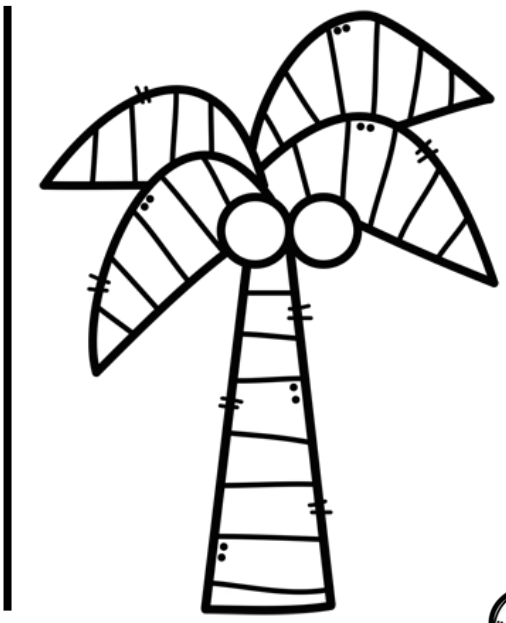

_____ cm

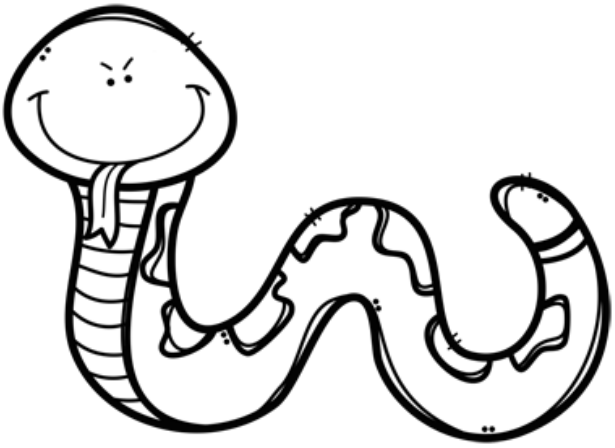

_____ cm

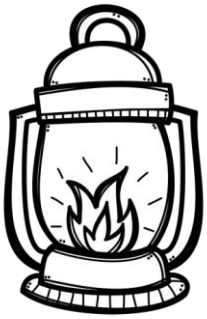

_____ mm

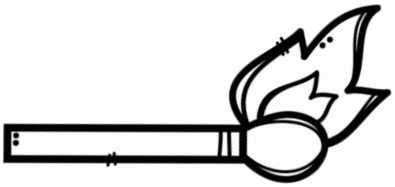

_____ mm

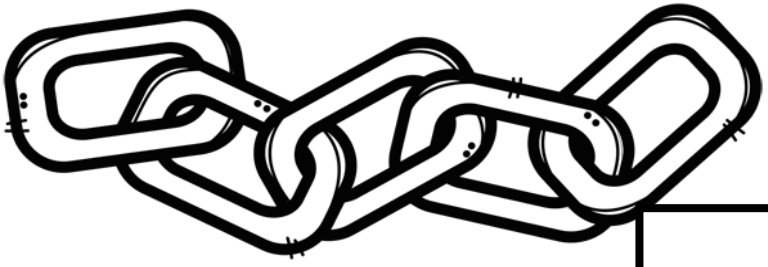

_____ cm

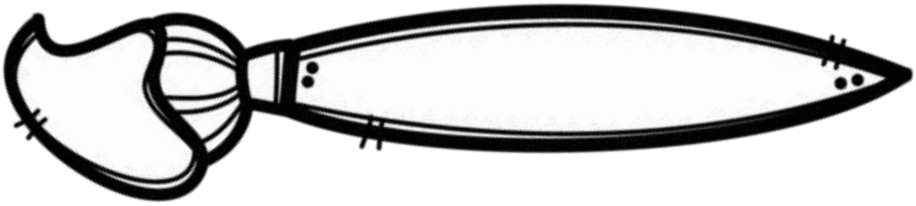

_____ mm

Jardin de Vicky