Name _____ K.OA.3

Number Bracelets: 3

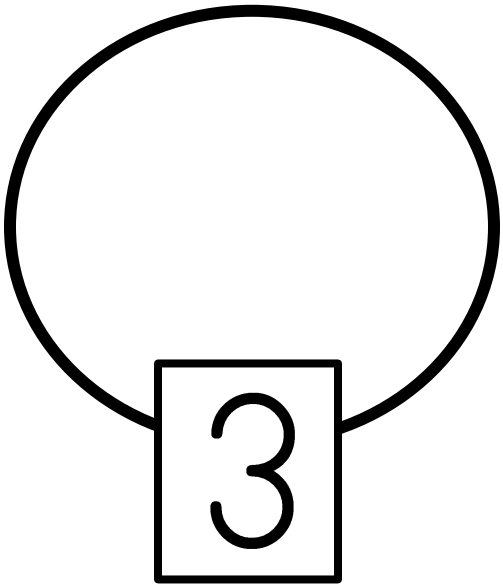

___ + ___ = 3

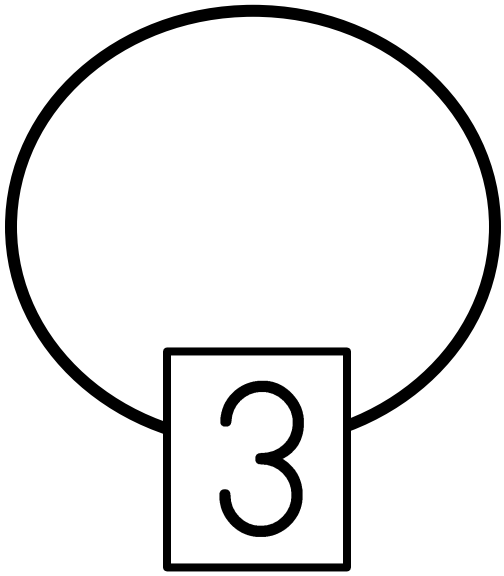

___ + ___ = 3

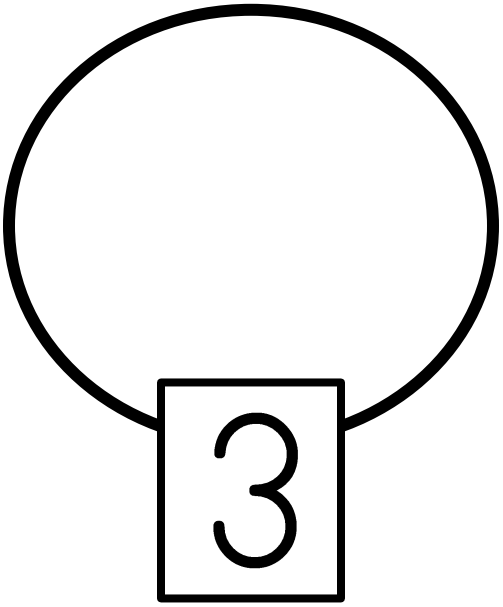

___ + ___ = 3

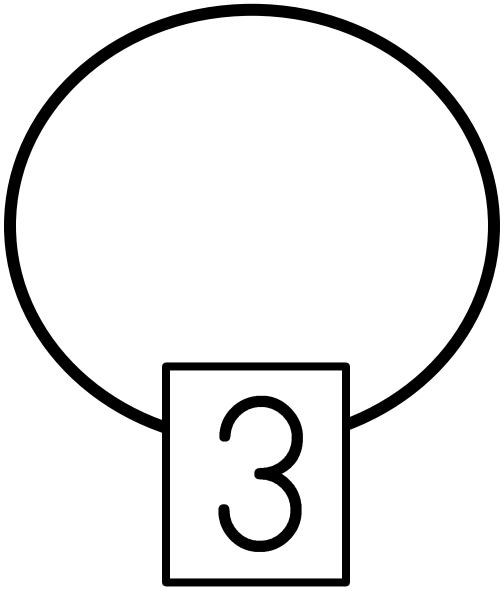

___ + ___ = 3

Name _____ K.OA.3

Number Bracelets: 4

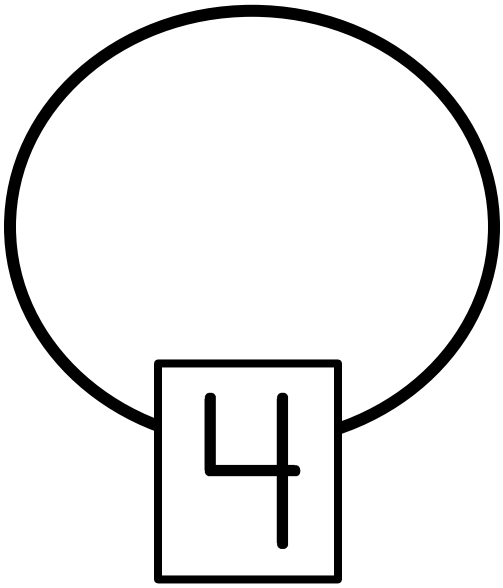

___ + ___ = 4

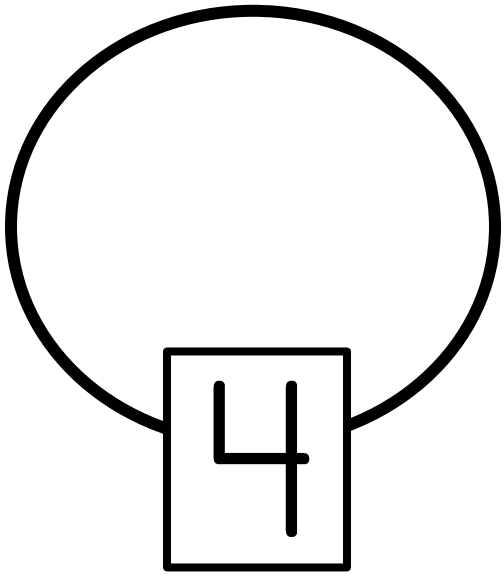

___ + ___ = 4

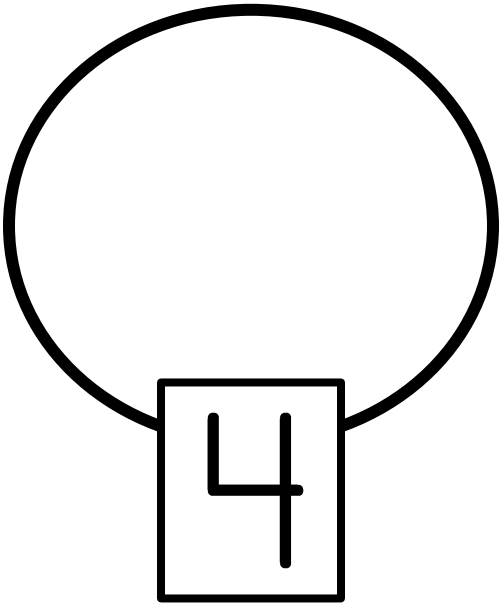

___ + ___ = 4

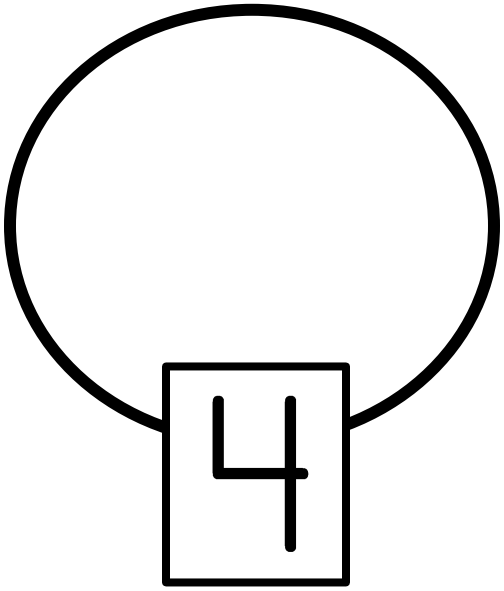

___ + ___ = 4

Name _____ K.OA.3

Number Bracelets: 5

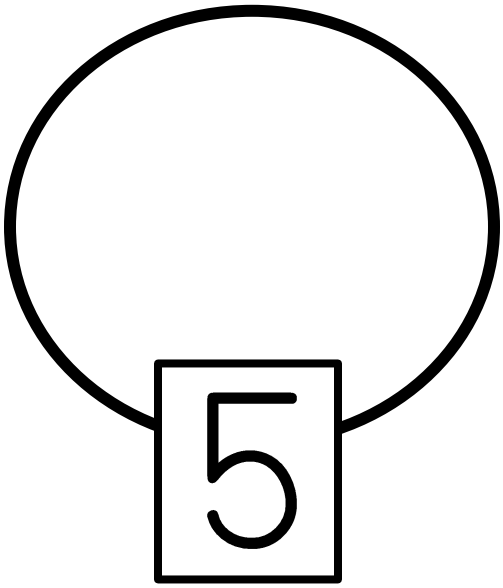

___ + ___ = 5

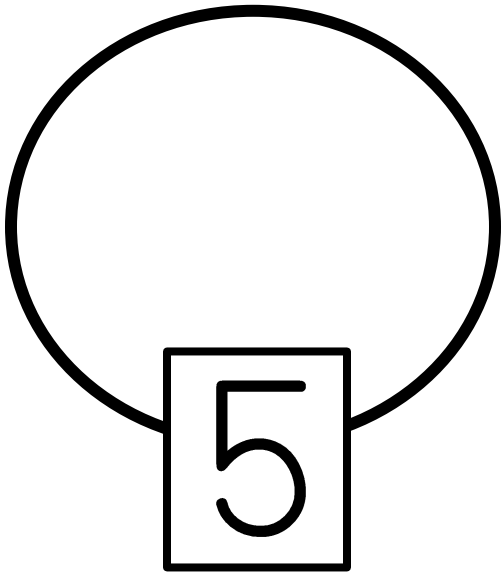

___ + ___ = 5

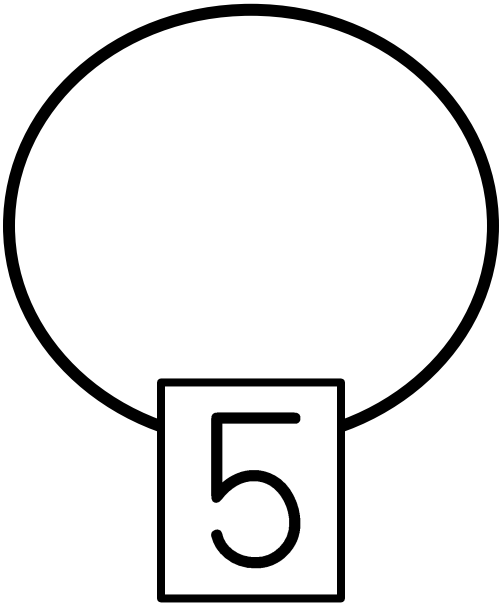

___ + ___ = 5

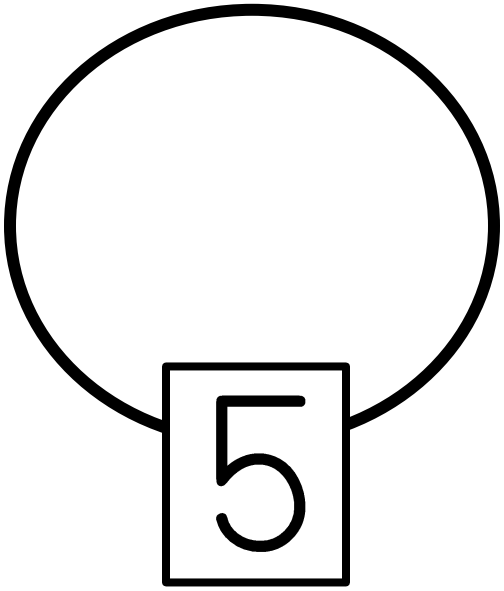

___ + ___ = 5

Name _____ K.OA.3

Number Bracelets: 6

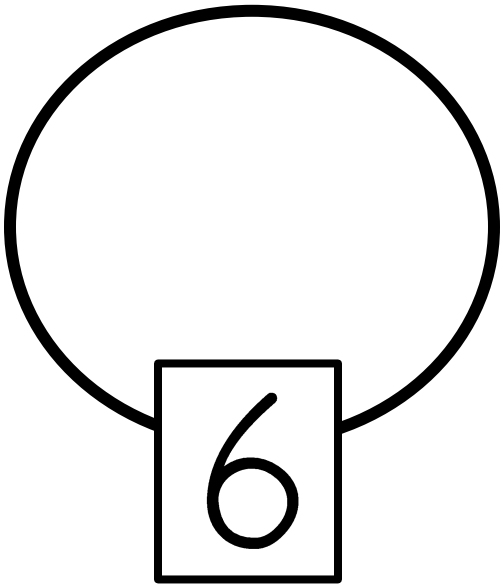

___ + ___ = 6

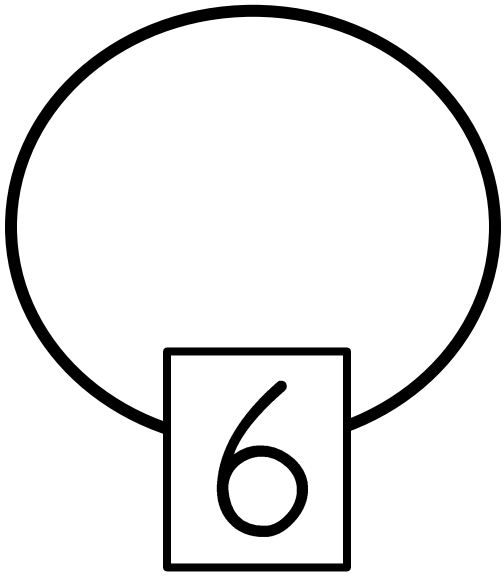

___ + ___ = 6

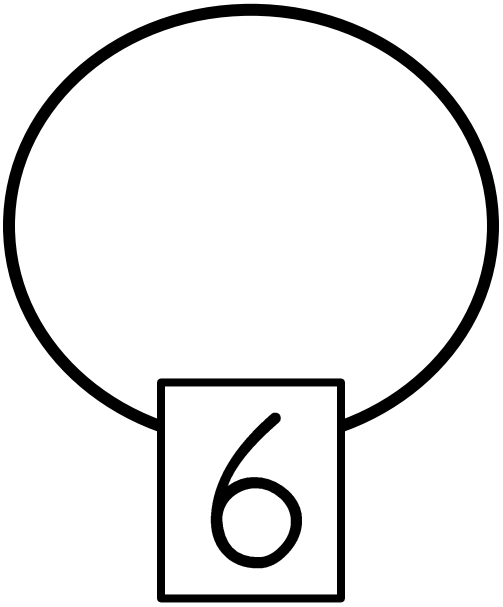

___ + ___ = 6

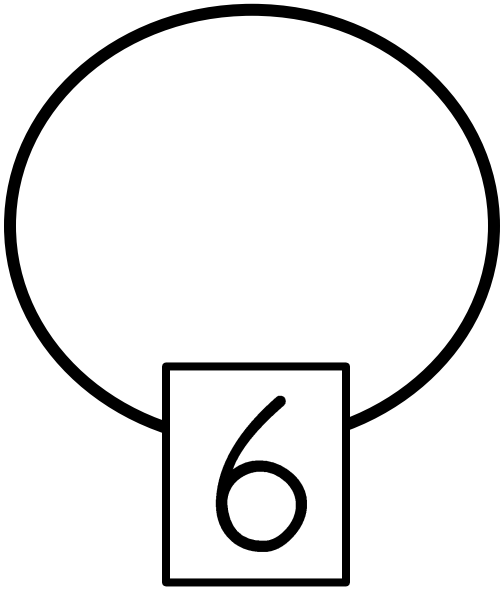

___ + ___ = 6

Name _____ K.OA.3

Number Bracelets: 7

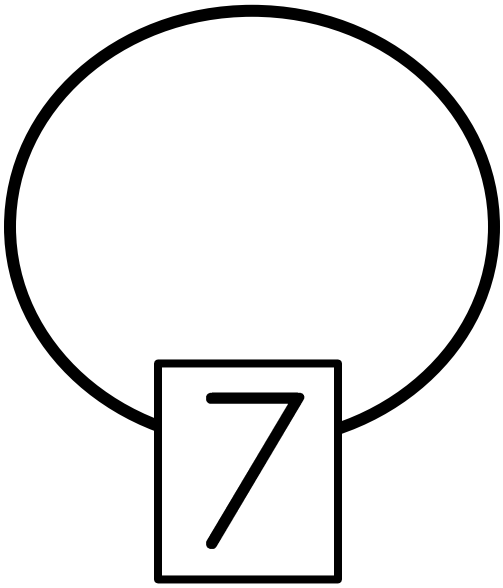

___ + ___ = 7

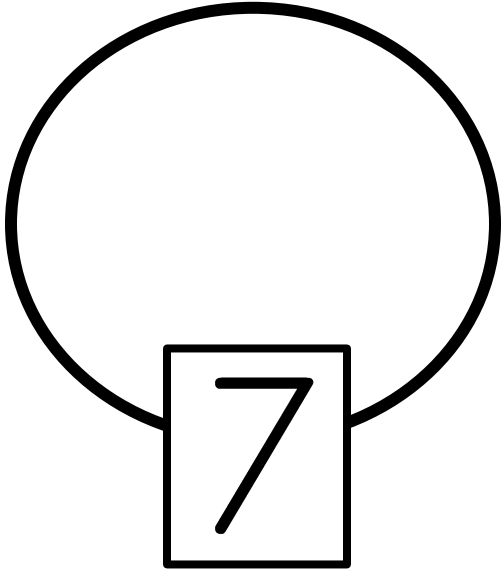

___ + ___ = 7

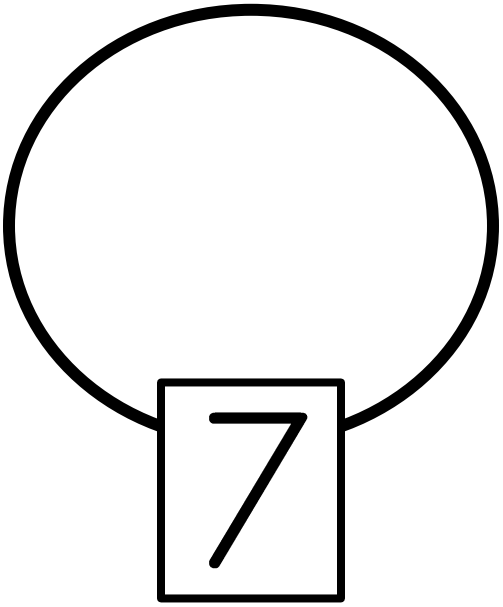

___ + ___ = 7

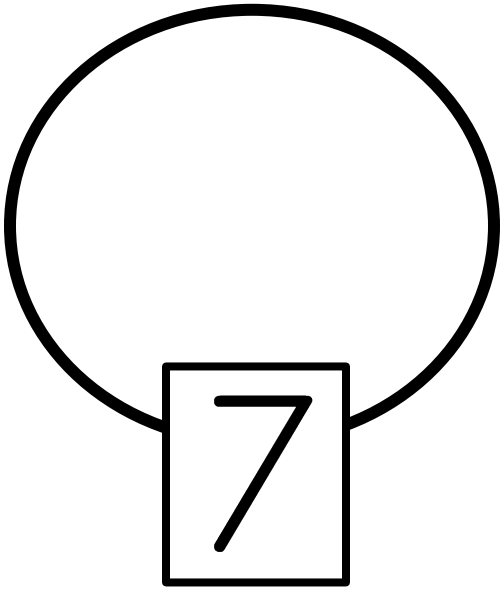

___ + ___ = 7

Name _____ K.OA.3

Number Bracelets: 8

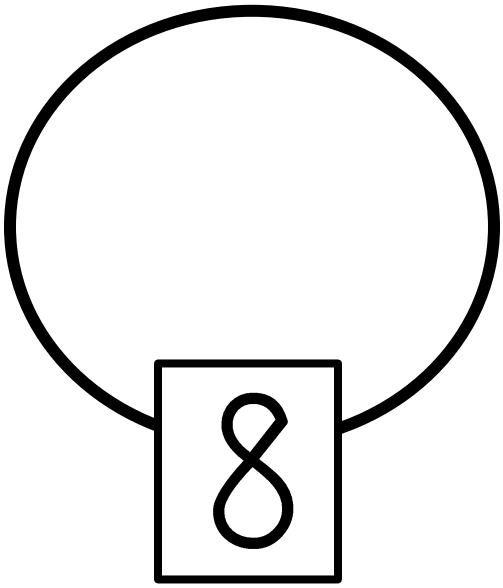

___ + ___ = 8

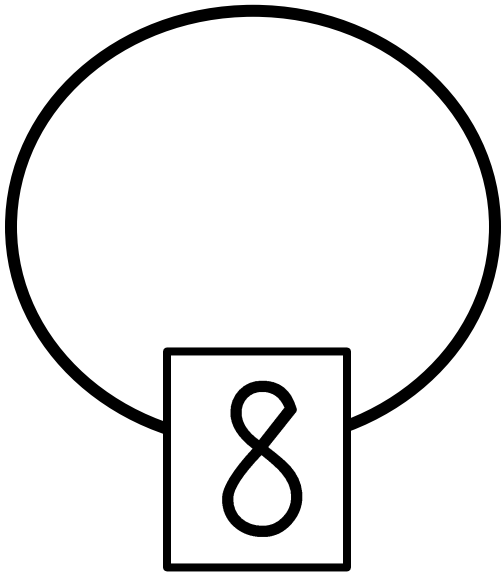

___ + ___ = 8

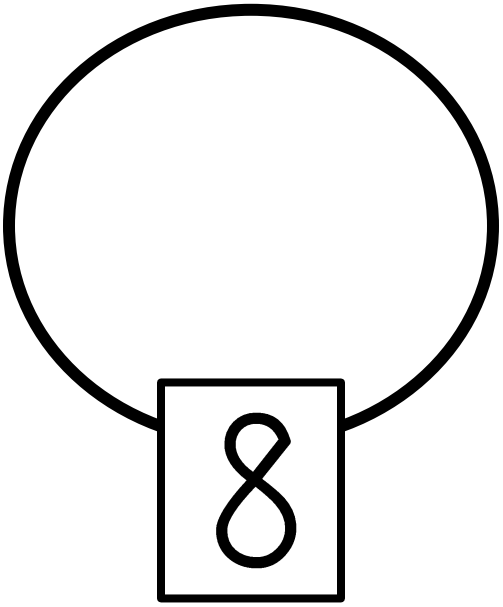

___ + ___ = 8

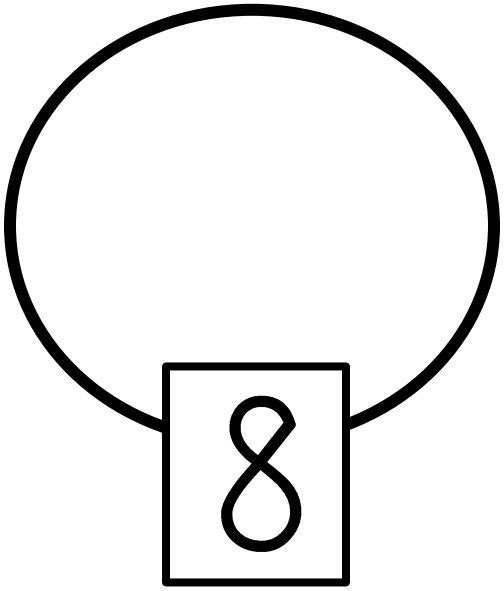

___ + ___ = 8

Name _____ K.OA.3

Number Bracelets: 9

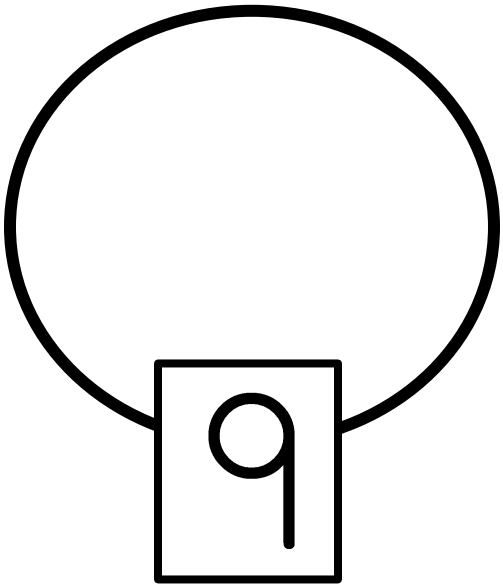

___ + ___ = 9

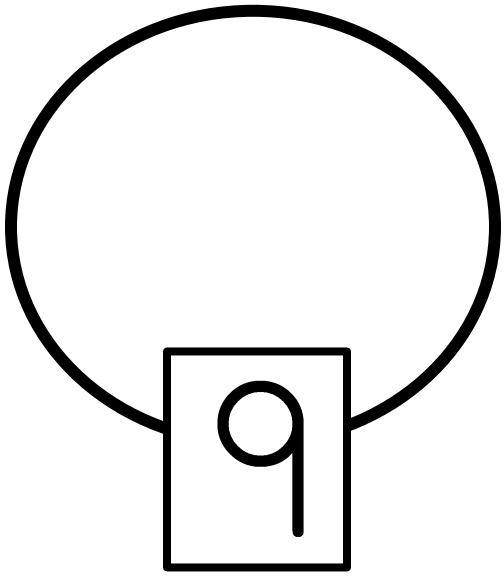

___ + ___ = 9

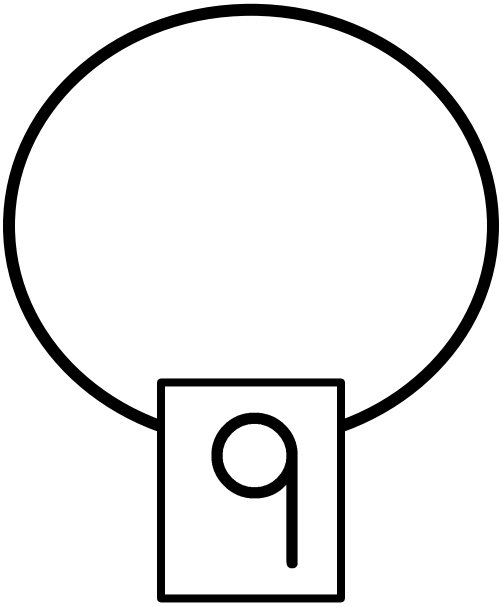

___ + ___ = 9

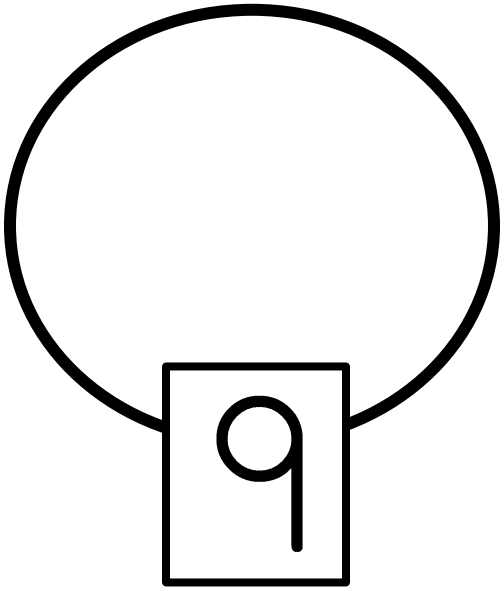

___ + ___ = 9

Name _____ K.OA.3

Number Bracelets: 10

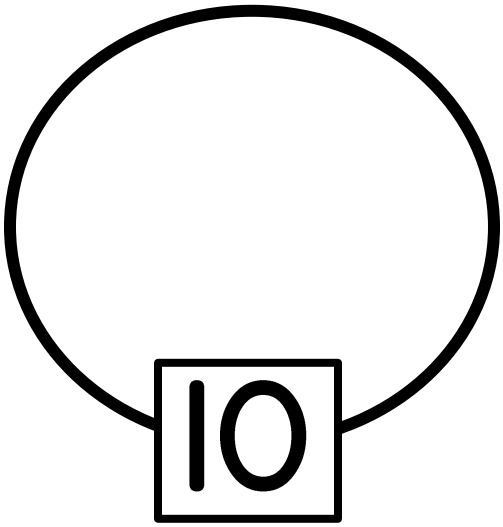

___ + ___ = 10

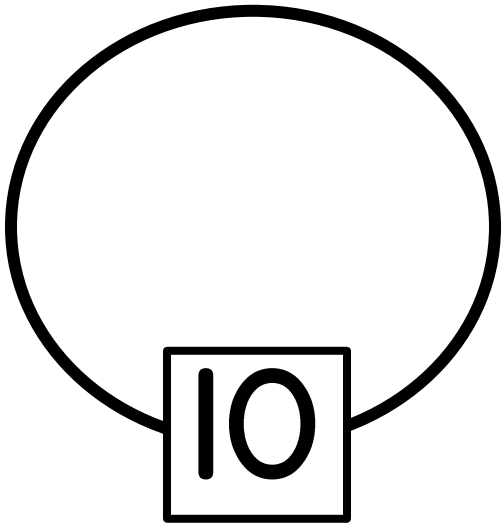

___ + ___ = 10

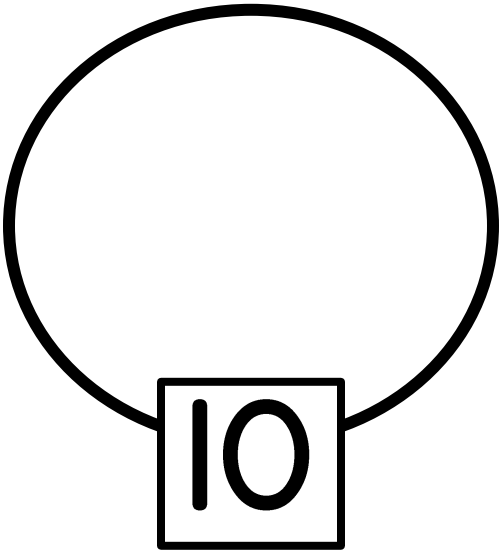

___ + ___ = 10

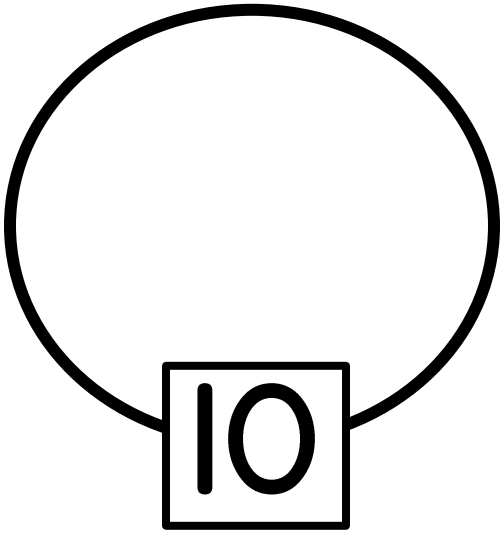

___ + ___ = 10