Name:_____ Date:_____

Shade the clock that matches the digital time.

01:00

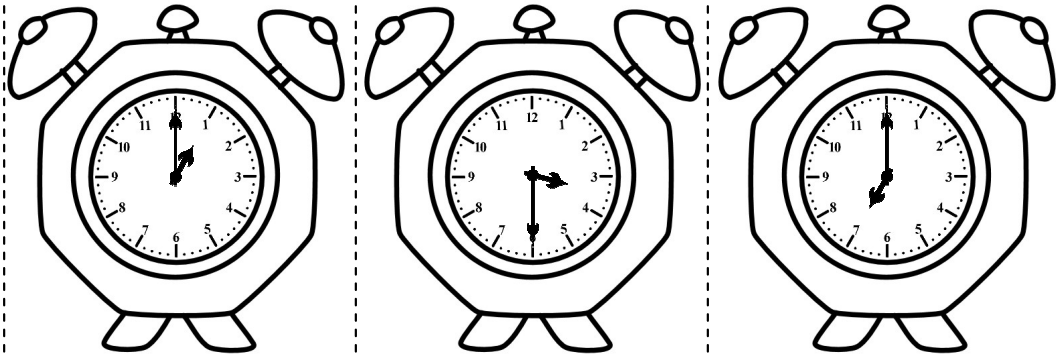

02:30

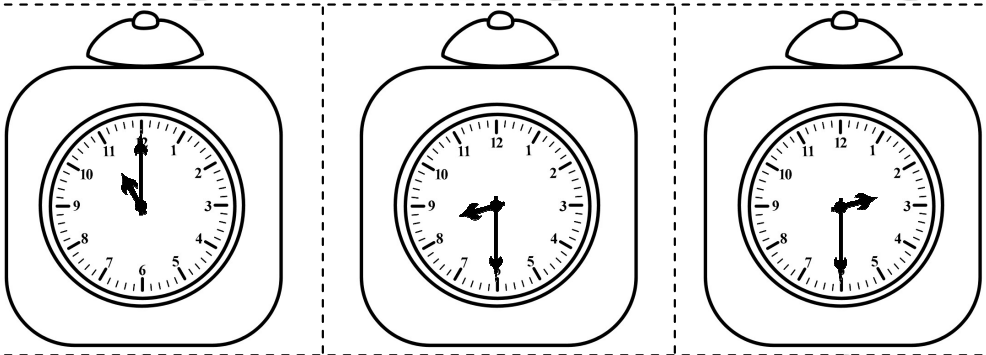

04:00

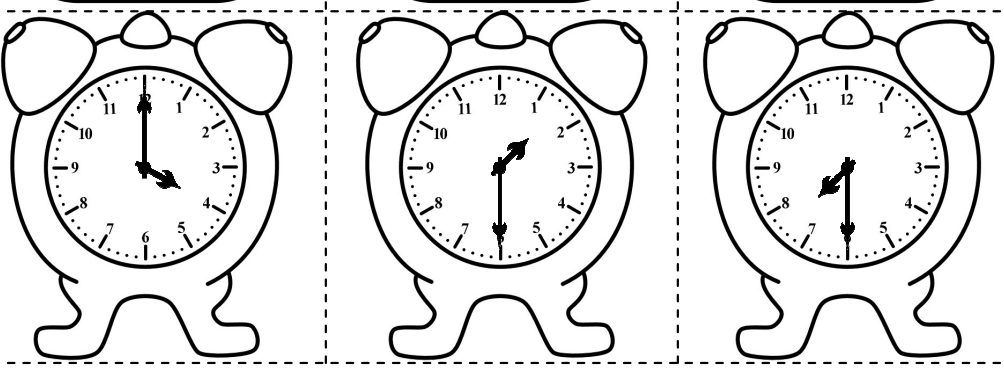

07:30

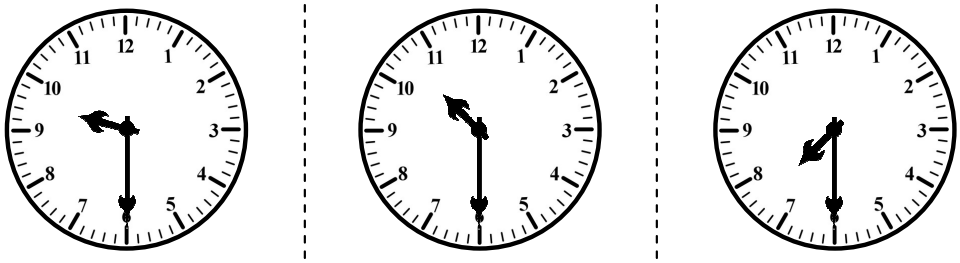

09:00

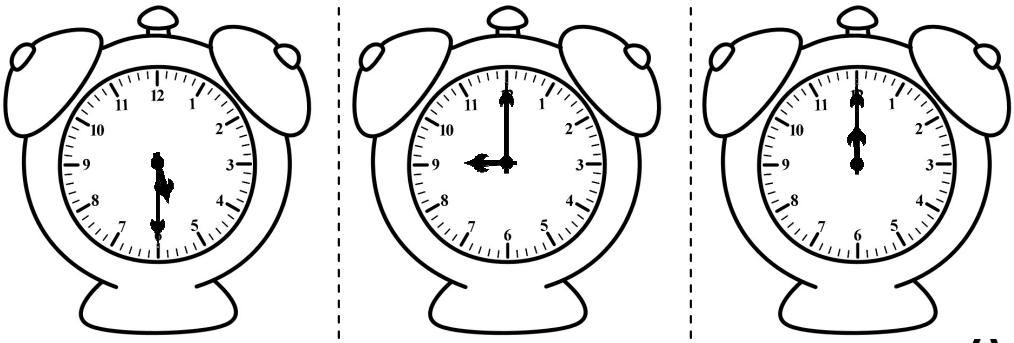

© 2016 Catia Dias. All rights reserved. https://always-teacher-forever-mom.com

Name:_____ Date:_____

TIME DETECTIVE

Read each story carefully. Draw the hands on the clocks to match the times mentioned in each story.

Arianna went to visit her grandmother in Paris. Her airplane left Canada at 3:30pm, and arrived in France at 9:30pm. She had no idea the trip would be so long!

Departure

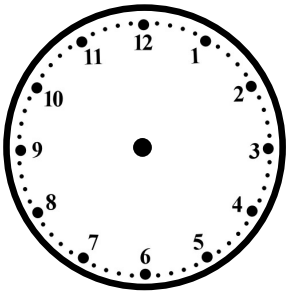

Arrival

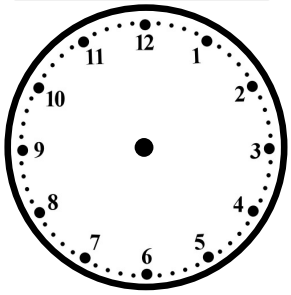

Oliver has a very busy day today! He got up early and had his breakfast at 7:30 am, but he was only able to eat lunch at 2 o'clock. However, he had an amazing time at the Zoo.

Breakfast

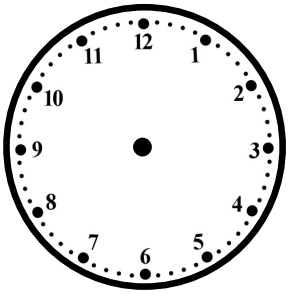

Lunch

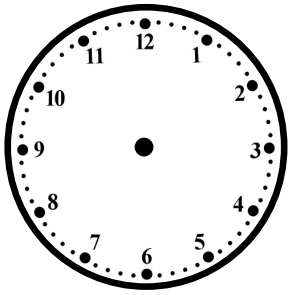

Maria is having a hard time deciding to which party she should go to. Her cousin's pool party starts at 3 o'clock. Her best friend's birthday party starts at half past four. Which one would you choose?

Pool Party

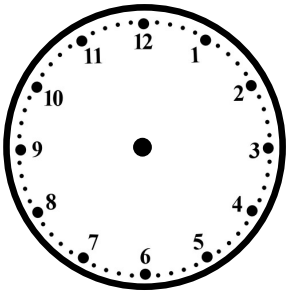

Birthday Party

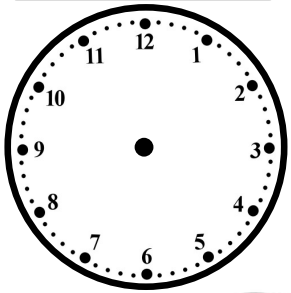

© 2016 Catia Dias All rights reserved. https://always-teacher-forever-mom.com

Name:_____ Date:_____

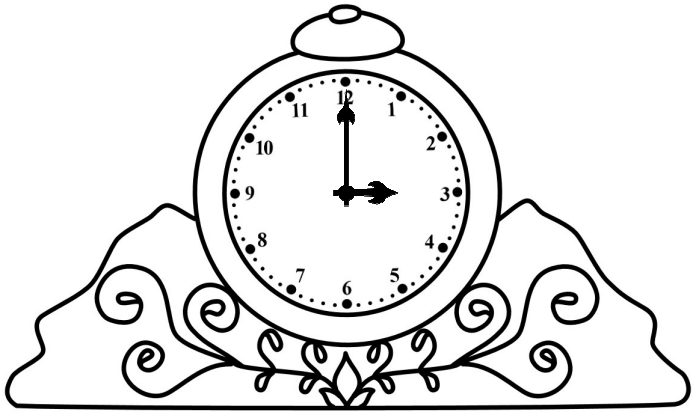

Look at the clocks and answer the questions.

1. How many hours? _____
2. How many minutes? _____
3. What time is it? _____

---

1. How many hours? _____
2. How many minutes? _____
3. What time is it? _____

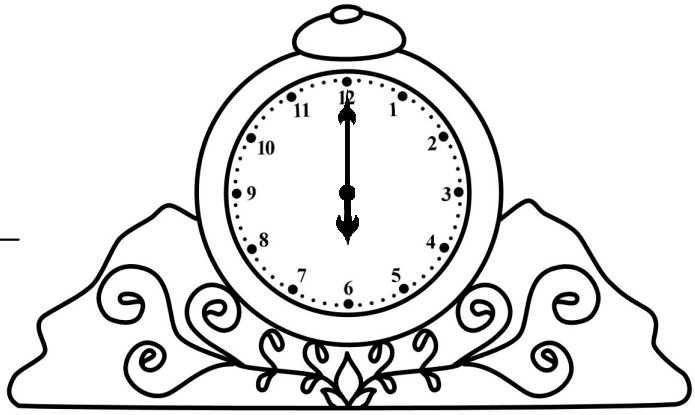

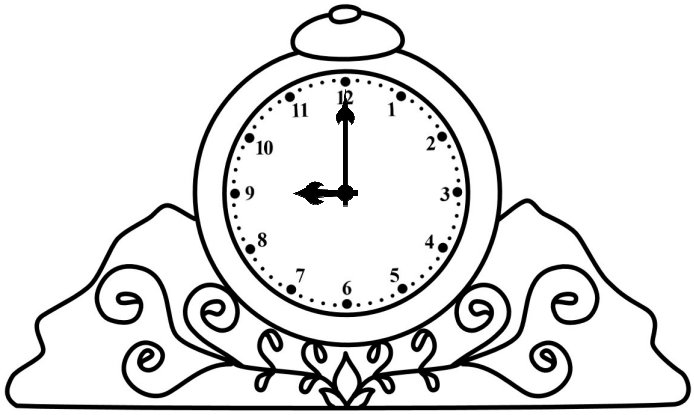

1. How many hours? _____
2. How many minutes? _____
3. What time is it? _____

1.

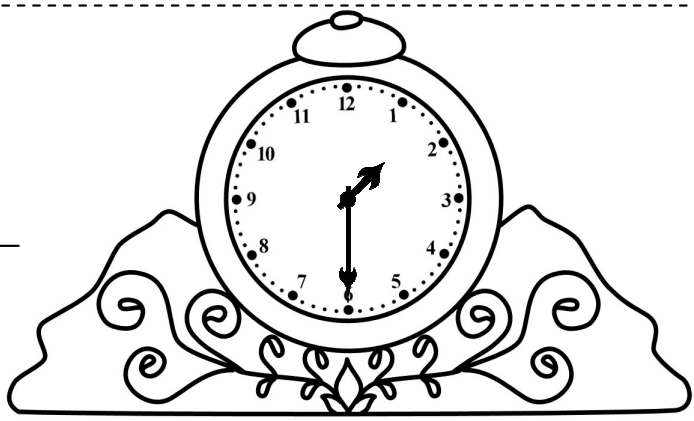

How many hours? _____
2. How many minutes? _____
3. What time is it? _____

© 2016 Catia Dias. All rights reserved. https://always-teacher-forever-mom.com

Name:_____ Date:_____

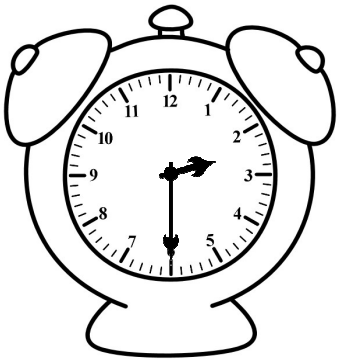

Circle the correct time.

- 2:30
- 10:00
- 3:30
- 5:00

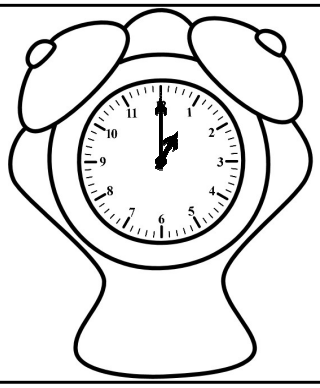

- 7:00
- 9:30
- 1:00
- 11:30

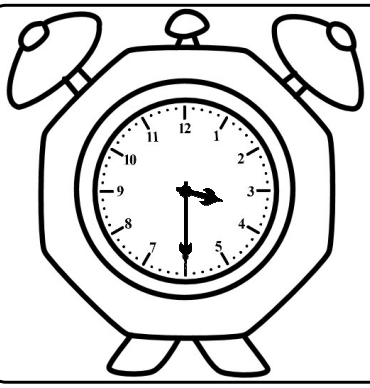

- 4:00
- 6:30
- 12:00
- 3:30

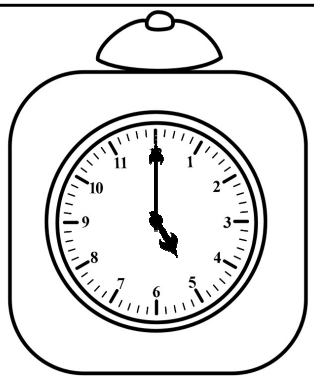

- 9:00
- 5:00
- 8:30
- 4:00

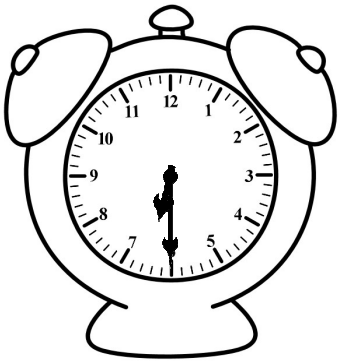

- 9:00
- 6:30
- 12:30
- 7:30

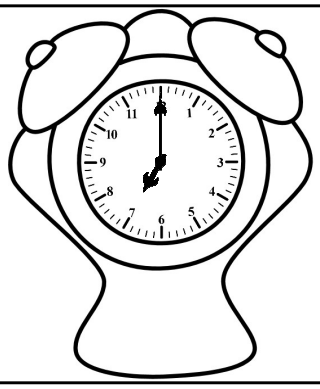

- 4:30
- 2:00
- 7:00
- 10:30

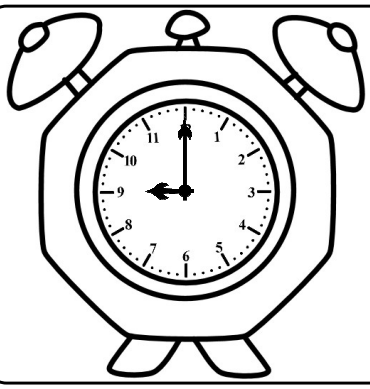

- 9:00
- 1:00
- 8:30
- 6:00

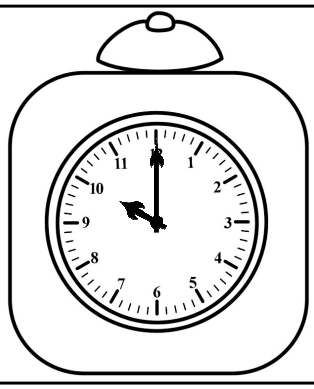

- 3:00
- 5:30
- 11:00
- 10:00

© 2016 Catia Dias All rights reserved. https://always-teacher-forever-mom.com