Name_____

Rounding to the Nearest Ten

Directions: Find each number on the number line and label it. Decide which ten the number is closer to and write your answer in the space provided.

1. 16

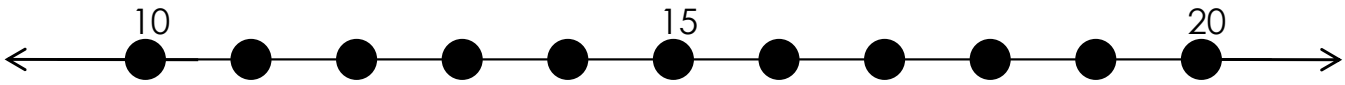

Is 16 closer to 10 or 20? _____

What is 16 rounded to the nearest 10? _____

2. 34

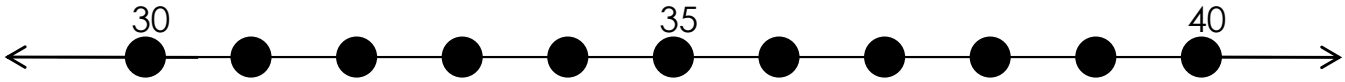

Is 34 closer to 30 or 40? _____

What is 34 rounded to the nearest 10? _____

3. 58

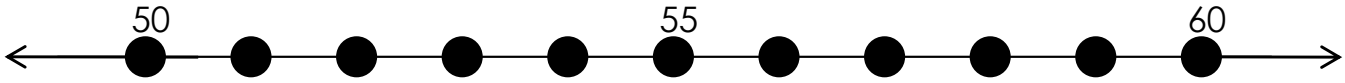

Is 58 closer to 50 or 60? _____

What is 58 rounded to the nearest 10? _____

4. 45

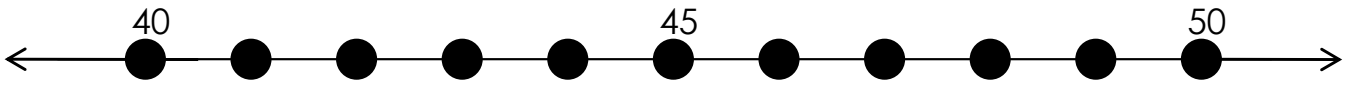

Is 45 closer to 40 or 50? _____

What is 45 rounded to the nearest 10? _____

5. 83

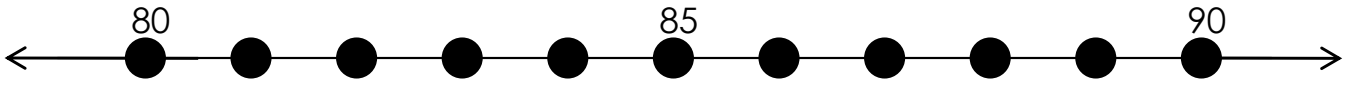

Is 83 closer to 80 or 90? _____

What is 83 rounded to the nearest 10? _____

6. 61

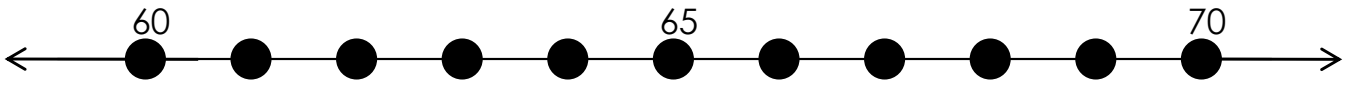

Is 61 closer to 60 or 70? _____

What is 61 rounded to the nearest 10? _____

Answer Key

1. 16 → rounds up to 20
2. 34 → rounds down to 30
3. 58 → rounds up to 60
4. 45 → rounds up to 50
5. 83 → rounds down to 80
6. 61 → round down to 60